Benchmarks for Angles

Activity 3

Use the construction triangles to estimate the size of the following angles. Describe the size of the angle using benchmarks as references; for example, the first angle is a little bigger than 30°, but smaller than 45°.

1.

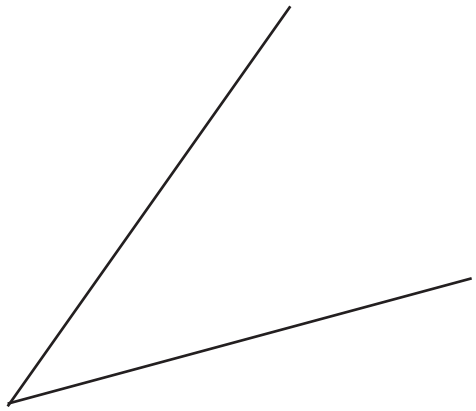

2.

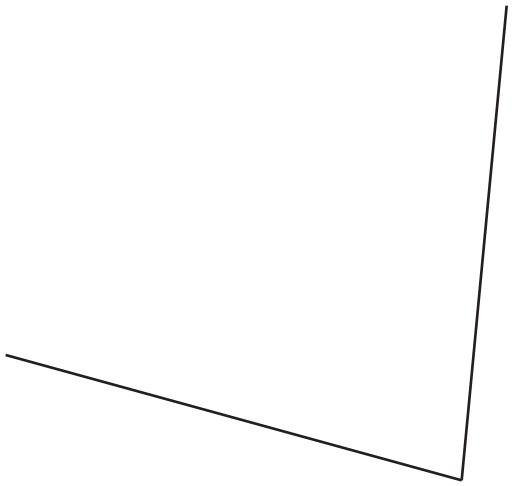

3.

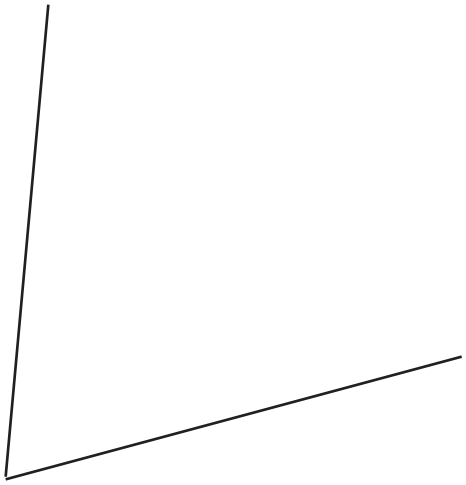

4.

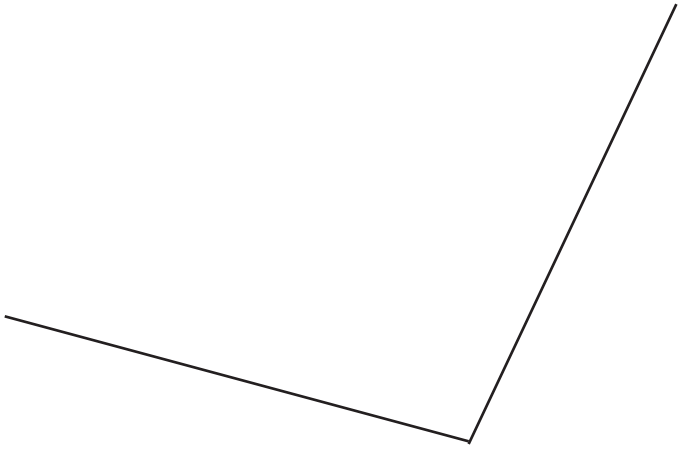