



Square of the Radius



Activity 2. Radius Square (continued)



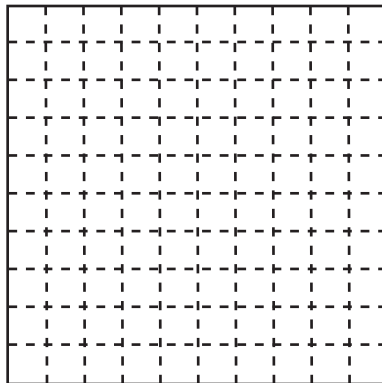
first radius square



second radius square



third radius square



fourth radius square

